かずと すうじ ⑮

なまえ

●どちらが大きい？

Draw a ○ in the (　　) for the group that has more.

① (　　)

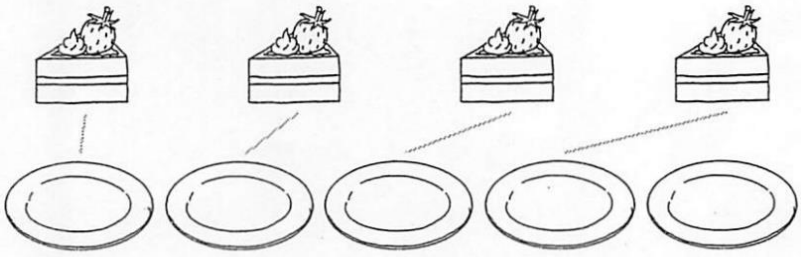

(　　)

② (　　)

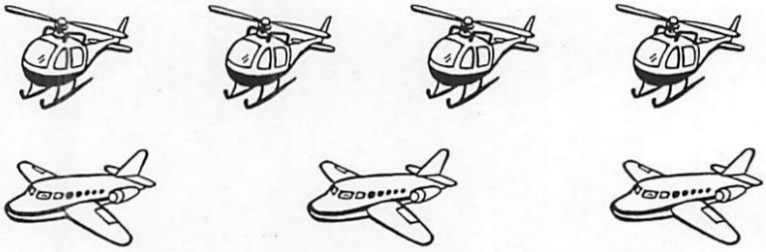

(　　)

③ (　　)

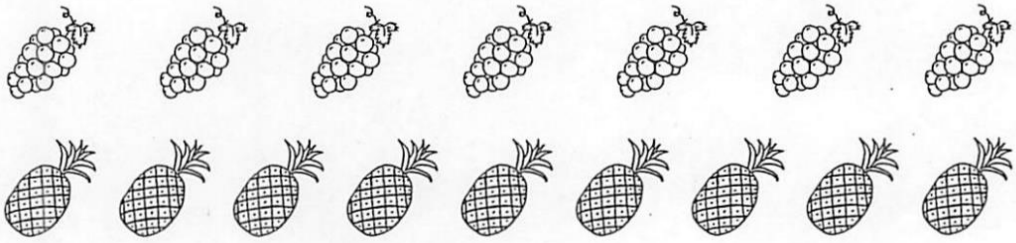

(　　)

④ (　　)

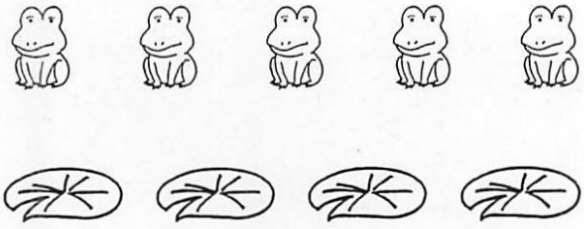

(　　)

⑤ (　　)

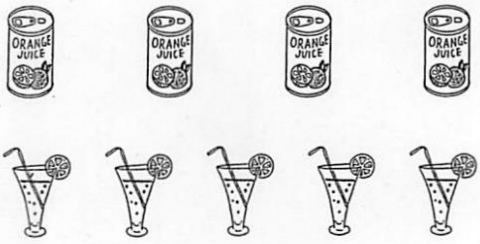

(　　)